KIGUMBA CENTRE NURSERY & PRIMARY SCH
Knowledge is Power

1st Term 2023 Holiday-Package

P.6 ENGLISH LANGUAGE.

NAME_____STREAM_____

A	
B	
T	

SECTION A

In questions1-5, fill in the blank spaces with the most suitable word.

1. _____should walk along the pavements.
2. _____is your best cyclist?
3. He is_____a cyclist nor a motorist.
4. The passengers paid their_____at once before they left the taxi.
5. The_____they chose for debate was rather interesting.

In questions 6-15, use the correct form of the word in brackets to complete the sentences.

6. Her_____pleased the on lookers. (honest)
7. Because of Ruth's _____,she was rewarded on the assembly. (clean)
8. Joan is the_____in the queue. (forty)
9. Anna's point of _____raised many suggestions. (inquire)
10. Teach them the correct_____of that word. (pronounce)
11. No sooner had the mainspeaker_____than we all kept quiet. (go)
12. Immediately they_____the snake, they made a lot of noise. (see)
13. They have never_____that Anthem. (sing)
14. They were advised not to commit any_____offence. (crime)
15. Mary _____up confidently and gav

e out her points. (stand)

In questions 16-17,Use the given words to make one meaningful sentence from each.

16. debt

_____

17. debate.

_____

Re-write the sentences 18-20, giving one word for the underlined group of words.

18. The topic for debate was too wide.

_____

19. The cyclist put on the hard cap on his head hurriedly.

_____

Re-write the sentences giving the plural of the underlined words.

20. Our motto is purity and no pain no gain.

_____

21. Peter counted one cow from the heard.

_____

Re-write the sentence giving the opposite of the underlined words.

22. Their guest was too smart.

_____

23. Her cleaniliness surprised us.

_____

Re-arrange the words below to make meaningful sentences

24. Pavements walk the pedestrians along.

_____

25. debate secretary points down A main a in writes.

_____

Write the following in full.

26. Hon._____

27. Shan't._____

Re-arrange in correct alphabetical order.

28. driving, drive, driver driven.

_____

29. elements , element, helmet, elementary.

_____

30. sport, spur, speak, spit.

_____

Re-write the sentences as instructed in the brackets.

31. Who is your class teacher Joseph asked. (Re-write and punctuate correctly)

_____

_____

32. The policeman saw the driver. The policeman stopped the driver.
(Begin: Immediately)

_____

_____

33. We crossed the road. The road was clear.(Use.....as soon as .....)

_____

_____

34. The pedestrian saw the mad man. The pedestrian ran. (Begin: No sooner.....)

_____

_____

35. The chairperson stopped the audience. The audience was making noise.
(Use .....because of.....)

_____

36. Namuli was rewarded. Namuli was clean. (Join using..... due to.....)

37. John did not see the thief. Mary did not see the thief. (Join using.....and neither.....)

38. You put up your hand.The chairperson will not choose you.
(Begin: Even though.....)

39. The driver is at the police.The driver's car got an accident.
(Join as one sentence using.....whose.....)

40. It is difficult to work with lazy members. (Begin: How.....)

41. They stole two oranges from the basket. (Re-write the sentence in interrogative)

42. She is not too far from the truth.(Re-write the sentence as an affirmative)

43. She speaks English fluently. (Re-write and add a correct tag)

44. Joan is fat. Ruth is fatter. (Join using.....not as.....)

45. The secretary will not write down your points. You have to explain each point.
(Begin: Unless.....)

46. The driver was fast. The pedestrian could not identify the driver.
(Join using:.....too.....to.....)

47. The main speaker is audible. Everyone can get her points.
(Join using .....such an.....)

48. We stood at the back. We wanted to hear the secretary' s summary.

(Join using.....so that.....)

_____

_____

49. She counted a scarf during her exercise. (Re-write the sentence into plural)

_____

_____

50. He returned the book to the person in charge of the library.
(Re-write the sentence giving one word for the underlined group of words)

_____

SECTION B.(50 Marks)

51.Read the passage below and in full sentence, answer the questions that follow.

One Monday morning, the people of Kitalo village woke up in the happy mood as usual by 8.00 o'clock in the morning, all the adults were in the gardens cultivating their pieces of land. The rainy season had just started so they were busy. The children were at school. This was the order of the day in their village.

By around midday, shock filled the village. It started as a rumour that a fatal accident had occurred along Nkolimbo road .Then the news spread all over the radio stations. A speeding taxi had overturned. Four people had died on spot. People rushed to the scene of accident to witness the situation on the ground. Some rushed there to help the casualties. Others only ran there to gaze and gather news they would spread. However, there are those who came to rob the victims. They picked any property that had scattered all over the place. They showed no mercy and sympathy to the people who were bleeding and dying.

The situation only normalized when the police arrived. According to the people who were present at the time of the accident, they blamed it on the taxi driver. He was over speeding yet that place is a black spot. It has a blind bend. Worse still, thas driver was drunk,the survivors reported.

More shocking to the sad news, was the fact that two of the accident victims were from this village. They had just boarded the taxi about a kilometer away from the scene of the accident. What a sorrowful moment the villagers had.

Questions

a. What is the passage about?

_____

_____

b. What is the main occupation of the people of Kitalo village?

_____

_____

c. Why were people sad on that day?

_____

_____

d. Where did the accident take place?

_____

_____

e. According to the passage, what caused the accident?

_____

_____

f. How many people from Kitalo village died?

_____

_____

g. Which people were merciless according to the passage?

_____

_____

h. Who do you think chased away the thieves?

_____

_____

i. Give another word which means fatal as used in the passage.

_____

_____

j. Suggest a suitable title to the passage.

_____

52. The sentences below are in wrong order. Re-arrange them to form a good story.

a. The shop attendant will give you a card.
b. This card contains a secret number covered by a silver seal.
c. After pressing*130*, the secret number and #, press the call button.
d. Ask the shop attendant for the airtime of your choice.
e. You will see a short message on your phone screen.
f. If it is Airtel, press *130*, the secret number and #.
g. This is how Airtime is loaded on a simcard.
h. This message will be showing you how much airtime you have loaded.
i. First run to the shop.
j. Scratch the silver seal in order to see the secret number.

_____

_____

_____

_____

53. Read the poem below and answer the questions that follow in full sentences.

Mechanic ! Mechanic!
Dressed in a blue overall.
Carrying a toolbox with with him,
Full of spanners, pumps and nuts.

Mechanic ! Mechanic!
Working on his customers' vehicles with care.
Those with engine problems, he handles with ease.
The one with punctures, rubber solution does it all.

Mechanic ! Mechanic!
So great you are!
Without your work,
We wouln't drive

Kirungi Liz (P.6)

Questions:

a. What is the poem about?

_____

_____

b. What does the mechanic wear?

_____

_____

c. If you want a spanner, where do you find it?

_____

_____

d. Why do you think the mechanic is important?

_____

_____

e. Mention the tools a mechanic uses to fix people's vehicles.

_____

_____

f. What does the mechanic use to repair tyres with punctures?

_____

_____

g. Why do you think the mechanic is so great?

_____

_____

h. In which class is the writer of the poem?

_____

_____

i. Give one word which has the same meaning as:
with ease:_____

j. Suggest a suitable title to the poem.

_____

_____

54. <u>Read the poster below and answer in full sentences the questions that follow.</u>

DEBATE DEBATE DEBATE

Zombo p/s versus Katawi Town Academy

Fri: 20th November, 2012.

Venue: Katawi Town Academy Mainhall

Time: 2:00p.m-5.00p.m

Motion: Girl Child Education Is a Must

Opposer: The hosting school

Proposers : zombo Primary school

Mr. Mugamba,

Head of department

Questions.

a. What is the notice about?

_____

_____

b. How long will the debate take?

_____

_____

c. When will the debate take place?

_____

_____

d. Where will the debate take place?

_____

_____

e. What is the motion of the debate?

_____

_____

f. At what time will the debate start?

_____

_____

g. Who wrote the notice?

_____

_____

h. Write another word that means the same as:

i. motion

_____

_____

ii. debate:

_____

_____

i. Which school will oppose the motion?

_____

_____

55. <u>The letter below was written by Kizza Jane.Read it carefully and fill in the blank spaces with suitable words to make it complete</u>.

(1) _____

P.O.BOX 23,

Kisubi.

(2) _____

Dear (3)_____,

It's been a while (4)_____I last talked to you. How are you mother? How are you doing with the business ? I am surely alive and kicking.

Ihave (5)_____to you this letter to express my (6)_____for the care you give me and for the (7)_____you paid for me to be at school. I am indeed(8)_____.please, mummy I would like to let you know that I love you so much. I always (9)_____ to God to keep you alive.

My God bless you ,mother.

Your daughter,

(10)_____

KIGUMBA CENTRE NURSERY & PRIMARY SCH

Knowledge is Power

1st Term 2023 Holiday-Package

P.6 MATHEMATICS

Time allowed: 2hours 30minutes

Name: ..... Stream:.....

SECTION A (40 MARKS)

1. Work out:

$$\begin{array}{r} 20 \\ -\ 9 \\ \hline \end{array}$$

2. Write 4031 in words.

3. Given that M = { boy } . Find the number of subsets in set M.

4.

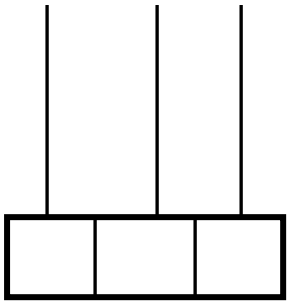

Write down the number shown on the tens abacus and complete it.

5. Express CXCIX in Hindu Arabic Numerals.

6. Round off 13, 853 to the nearest thousands.

7.

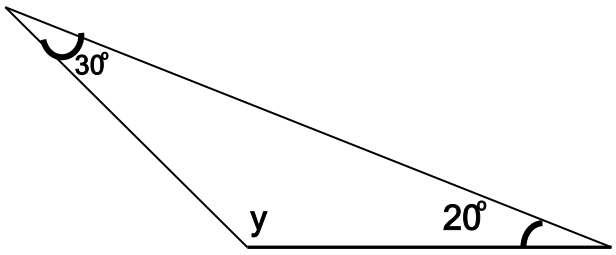

Find the value of y in the figure.

8) Simplify: $\frac{2}{3} + \frac{3}{4}$

9) Given that Q = $\{1, 2, 3, 4, 5\}$ and

R = $\{2, 4, 6, 8.\}$

Find n(QUR)

10. Divide: 2424 by 6

11. Find the prime factorization of 36 in a power form.

12. In a class of 72 pupils, $\frac{5}{8}$ are girls and the rest are boys. Find the number of girls in that class.

13. In a box, there are 12 black pens. 8 red pens and 6 blue pens. Find the probability that Kamau picks a red pen.

14. Find the sum of the first 4 prime numbers.

15. Write in figures: four hundred three thousand six hundred four.

16.

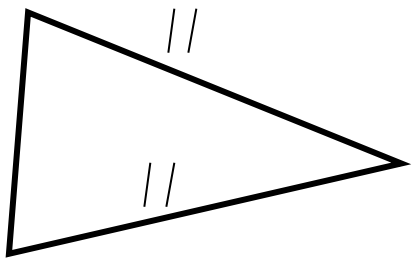

Draw and give the number of lines of symmetry the shape has

17. Find the square root of 16.

18. Solve: $2x - 8 = 0$

19. 3 pens cost sh. 900. How many pens would be bought using sh. 2400?

20.

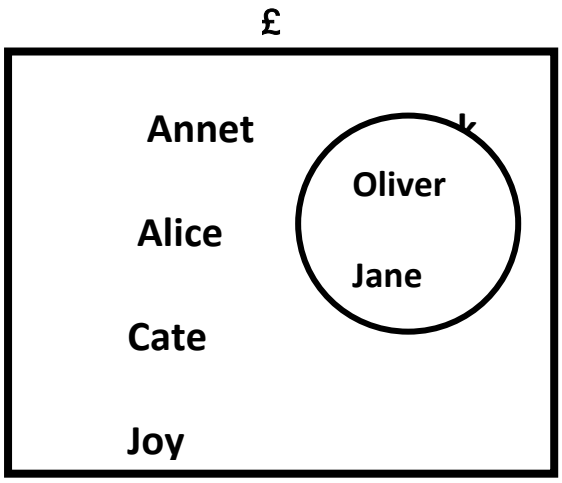

Study the Venn diagram below and find $n\ (k^1)^0$

SECTION B

21. In a class of 72 students, 50 students passed mathematics (M), 60 students passed English (E), x students passed both subjects and 3 students failed both.

a)

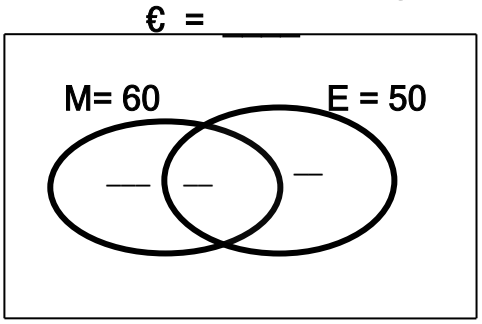

Complete the Venn diagram.

b) How many students are represented by letter x.

c) Find the number of students who passed only on subject.

22. The transport fare from Entebbe to kampala is sh. 2500 and sh.3000 from Kampala back to Entebbe in a taxi. If the taxi has 4 seaters of 3 passengers each;

a) Find the maximum number of passengers the taxi can take a time.

b) How much money is collected from all the passengers from Entebbe to Kampala when its full to capacity?

c) If the taxi goes and comes back when it is full to capacity find the total amount of money collected from all the passengers.

23.

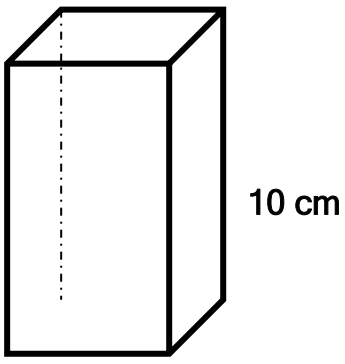

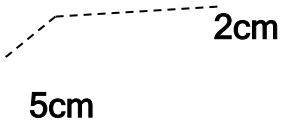

Study the cuboid and answer the questions about it.

a) Find its volume.

b) Find its total surface area.

c) How many edges does it have?

24a) Arrange $\frac{1}{2}$, $\frac{1}{4}$, $\frac{2}{3}$ in ascending order.

b) Work out: $\frac{3}{4} - \frac{1}{5}$

25.

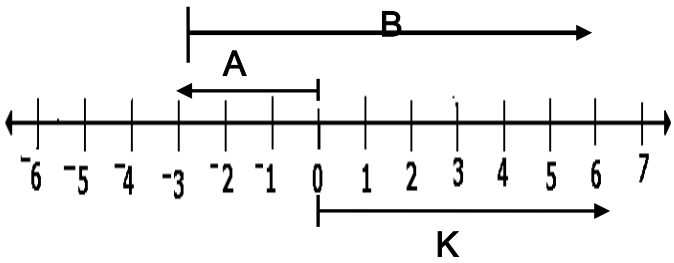

Study the number line and write the integers shown by the arrows on the number line.

Arrow A = _____

Arrow B = _____

Arrow C = _____

c) Write the mathematical statement shown by the arrows on the number line.

26a)

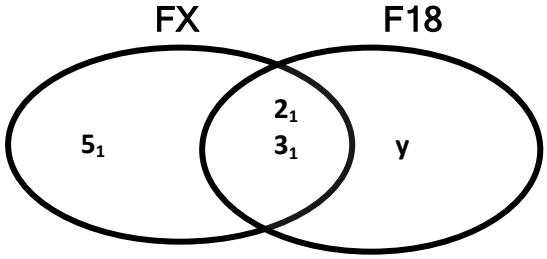

Given that;

a) Find the G.C.F of X and 18.

b) Find the value of y.

c) Find the L.C.M of X and 18.

27. A pupil scored the following marks out of 10.

7, 8, 6, 8, 9, 7, 8, 6, 8, 3

a) Find it's average mark.

b) Find the modal mark

c) Find the median mark.

28. A girl tossed a die in a Ludo game find the probability that;

a) An even number showed up.

b) A number greater than 2 showed on top.

c) A factor of 6 showed on top.

29a) If a= 2, b= 6 and c = 3

i) Evaluate a + b + c

ii) Find the value of $\frac{bc}{a}$

b) John is 3 years older than Tom. If Tom is 8 years. How old is John?

30. Find the size of angle y.

a)

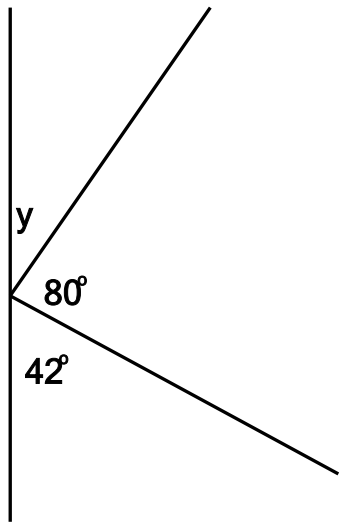

b)

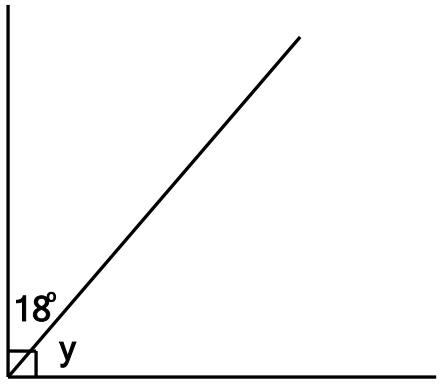

b) If she remained with sh.420, how much money did she have before?

31a) A school girl bought the following items.

-2 dozens of books at sh. 6000 per dozen.
-½ kg of salt at sh. 2000 a kg
-4 pens at sh. 2800

a) Find her total expenditure.

32. The table shows the number of apples a trader sold in five days.

Days	Number of Apples
Mon	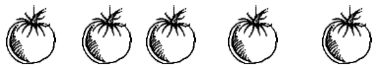
Tue	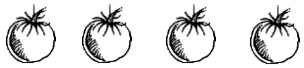
Wed	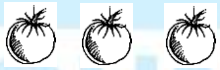
Thur	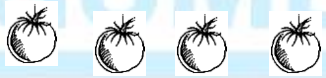
Fri	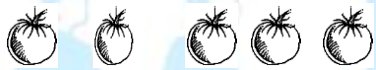

If 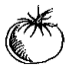 stands for 5 apples,

a) When was the smallest number of apples sold?

b) Find the range between the number of apple sold on Wednesday and Friday.

c) How many apples were sold in the five days altogether?

KIGUMBA CENTRE NURSERY & PRIMARY SCH
Knowledge is Power

1st Term 2023 Holiday-Package

P.6 SOCIAL STUDIES

NAME: _____STREAM:_____

SECTION A: (40 MARKS)

1. Musana wanted to find the direction of Kisubi Girls' from Kampala. Which instrument can she use?

   _____

2. Give one reason why people are not allowed to settle in wetlands.

   _____

3. Mention the social service provided by Doctors.

   _____

4. In what way does man benefit from water sources near him?

   _____

5. Name the official language spoken in offices and schools of Uganda.

   _____

6. What made Dr. Louis Leakey important in the history of East Africa?

   _____

7. Name the traditional ruler in Uganda who refused the formation of East African Federation.

   _____

8. What makes Rwanda to be a landlocked country?

   _____

9. Identify one country which is still a new member of the East African Community.

   _____

10. State one reason why people migrate today.

    _____

11. Identify one form of child abuse observed in Uganda today?

_____

12. In which way is Kasubi tombs important to Buganda kingdom?

_____

13. Suggest one way a school needs a library.

_____

14. In which one way do parents help the government to promote U.P.E and U.S.E?

_____

15. Of what economic importance are Stone Age sites to a country?

_____

16. What aspect on the court of arms shows that God loves your country?

_____

17. Suggest one reason why man has destroyed the natural vegetation of Uganda.

_____

18. If a teacher wanted to set up an industry on Ssese Islands, What industry would you advise him to set up?

_____

19. Identify one way the discovery of fire changed the early man's way of life.

_____

20. Identify the problem people who live a long Mt. Elgon face as a result of heavy rainfall.

_____

21. State one common problem Uganda shares with Rwanda in carrying out international trade.

_____

22. How was the discovery of iron smelting important to the early man?

_____

23. In which one way is the East African Community beneficial to the member countries.

_____

24. State the difference between lines of latitudes and lines of longitudes.

_____

25. Mention any one national symbol of Uganda that is the same as that of Tanzania, Kenya and Burundi.

_____

26. Give at least one factor that made the Nilotics change from pastoralism to mixed farming after settlement.

_____

27. A part from sunny season, under which other weather condition does one use an umbrella.

_____

28. Where do we find the headquarters of the East African Community?

_____

29. What is meant by the term agro- based industries?

_____

_____

30. Identify one raw- material used in making cement.

_____

31. State one cause of road accidents.

_____

32. Suggest the major reason why Arabs came on the East African Coast?

_____

<u>For Questions 33-40 answer Either Christianity Or Islam BUT NOT BOTH in one number.</u>

33. Either: Give one reason why Christians fast during lent season.

_____

Or: suggest one reason why Moslems fast during the month of Ramadhan?

_____

34. Either: Why do Christians celebrate Easter Sunday?

_____

Or: Why do Moslems celebrate Idi- eli- fitri?

_____

35. Either: Why did Jesus die on the cross?

_____

Or: Why did Allah create man in his image?

_____

36. Either: Give one reason why Christians pray to God.

_____

Or: Why do Moslems pray 5 times daily?

_____

37. Either: How did God fulfill His plan of man's salvation?

_____

Or: In which one way does one become a Moslem?

_____

38. Either: What should a Christian do when he breaks one of the 10 commandments?

_____

Or: What should a Moslem do when he breaks one of the 5 pillars?

_____

39. Either: Write one way man becomes a true child of God.

_____

Or: Why did Allah send Prophet Mohammed on earth?

_____

40. Either: What title do we give the followers of Jesus?

_____

Or: What title do we give to the followers of Mohammed?

_____

SECTION B (60 MARKS)

41. (a) What is trade?

_____

_____

(b) Give three reasons why countries trade with each other.

(i) _____

(ii)_____

(iii) _____

42. (a) What are landlocked countries?

_____

_____

(b) Give one landlocked country in East Africa.

_____

(c) Suggest 2 challenges faced by landlocked countries of East Africa while carrying out International trade.

(i) _____

(ii) _____

43. (a) Mention any two sources of water.

(i) _____

(ii) _____

(b) Suggest any 2 ways water sources are misused in East Africa.

(i) _____

(ii) _____

44. (a) What is vegetation?

_____

_____

(b) Give one economic importance of vegetation.

_____

(c) Suggest any two ways of caring for vegetation.

(i) _____

(ii) _____

45. (a) Why did the British sign agreements in Uganda?

_____

_____

(b) Suggest 3 ways in which the 1900 Buganda Agreement affect the Buganda Kingdom.

(i) _____

(ii) _____

(iii) _____

46. (a) Write EAC in full

_____

_____

(b) Where are the headquarters of East African Community?

_____

(c) Give two reasons why the East African community was formed.

(i) _____

(ii) _____

47. (a) State the economic importance of Olduvai George to the government of Tanzania.

_____

(b) Why is East Africa refered to as the cradle land of man kind?

_____

(c) Suggest 2 uses of a dog to the early man.

(i) _____

(ii) _____

48. (a) What is the largest Ethnic group of people in East Africa?

_____

(b) Suggest 3 reasons why people migrated long ago.

(i) _____

(ii) _____

(iii) _____

49. (a) Write down 3 contributions of Arabs in East Africa.

(i) _____

(ii) _____

(iii_____

(b) In which way was Swahili culture formed?

_____

50. (a) What are children's rights?

_____

_____

(b) State any two examples of children's rights you know.

(i) _____

(ii) _____

(c) Mention any one way children's rights are abused in East Africa today

_____

<u>For questions 51-55 answer Either Christianity Or Islam BUT not both in a number.</u>

51. (a) Either: Who is a Prophet?

_____

_____

(b) Mention any two Prophets mentioned in the Bible.

(i) _____

(ii) _____

(c) How did Stephen meet his death?

_____

Or: (a) Who is a Martyr?

_____

_____

(b) Why are there few Martyrs today?

_____

(c) Give any two ways how a Muslim can overcome temptations.

(i) _____

(ii) _____

52. Either: (a) Who led the Israelites out of Egypt?

_____

(b) Write down any two plagues God sent to the Egyptians before Israelites left.

(i) _____

(ii) _____

(c) Name Moses' brother who helped him to liberate the Israelites.

_____

Or: (a) How is an Imam important in the Islamic faith?

_____

(b) Write down any three obligatory prayers said by Muslims daily.

(i) _____

(ii) _____

(iii) _____

53. Either: (a) What miracle did Jesus perform at Cana?

_____

(b) Mention any two people whom Jesus raised from the dead.

(i) _____

(ii) _____

(c) Give any one reason why Jesus performed miracles.

_____

Or: (a) Mention any four Prophets according to the Quran.

(i) _____

(ii) _____

(iii) _____

(iv)_____

54. Either: (a) What does the term "Gospel" mean?

_____

_____

(b) Write down any three books of Gospel in the Bible.

(i) _____

(ii) _____

(iii) _____

55. Either: (a) Name the worshipping place for Christians.

_____

(b) Give any one reason why Christians pray to God?

_____

(c) Write down any two Christian names.

(i) _____

(ii) _____

Or: (a) what do we call the place of worship for Muslims?

_____

(b) Give any one reason why Muslims pray to Allah.

_____

(c) Write down any two Muslim names.

(i) _____

(ii) _____

KIGUMBA CENTRE NUR. & PRI SCH. KNOWLEDGE IS POWER

KIGUMBA CENTRE NURSERY & PRIMARY SCH
Knowledge is Power

1st Term 2023 Holiday-Package

P.6 Integrated Science

Time allowed: 2 hours and 15 minutes

Name: _____ Stream: _____

SECTION A (40 marks):

1. Name the part of the plant used that makes food.

_____

2. Give one reason why bees swarm.

_____

3. State one similarity between birds and fish.

_____

4. Why should food be cooked before eating it?

_____

5. Name one breed of sheep reared for wool production.

_____

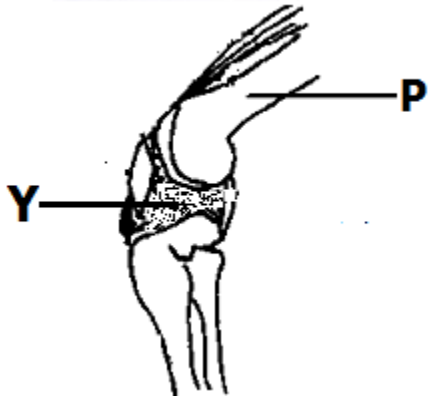

Use the diagram below to answer question 6 and 7.

6. Name part labeled Y**.**

_____

7. Apart from the knee, state any other part of the body where such a joint is found.

_____

8. State one danger of too much rainfall.

_____

9. Give the term used to describe a special structure where chicks are kept.

_____

10. How can animals be used as energy resources?

_____

11. Gundi's baby had a swollen moon face and brown hair. Name the deficiency disease Gundi's baby was suffering from.

_____

12. State one human activity that degrades soil.

_____

13. Give one reason why people take alcohol.

_____

14. How do hookworm enter ones body?

_____

15. What happens to light rays as they travel from one medium to another?

_____

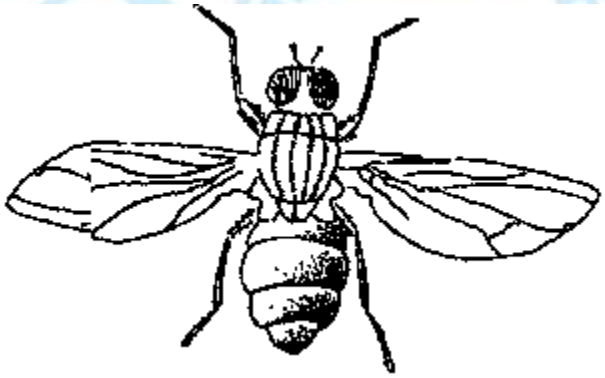

Use the diagram of the vector below to answer question 16 and 17.

16. Name the vector.

_____17.

Mention one disease spread by such a vector.

_____

18. State one way animals depend on plants.

_____

19. How does paddock grazing control tick in cattle?

_____

20. Give one reason why parents are advised to take their children for immunisation?

_____

21. If you were a father, why would you try very hard to avoid an extended family?

_____

22. How are the incisor teeth useful to man?

_____

23. Why are people warned against smoking in a public place?

_____

24. Name one example of an electrolyte.

_____

25. In the space provided, draw the blood cell that defends the body against germs.

26. When making charcoal, why is wood covered with soil?

_____

27. Besides producing hormones, state any other function of the ovary in animals.

_____

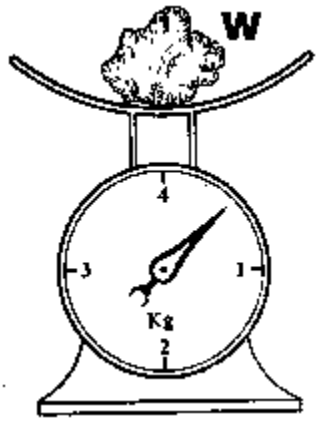

The diagram below shows one of the instruments used in measuring mass. Use it to answer questions 28 and 29.

28. What is the mass of substance W?

_____

29. Why can't the above instrument measure a mass of 7kg?

_____

30. Mention the body organ that is affected by hepatitis.

_____

31. What term is used to refer to drugs used to treat common diseases in a community?

_____

32. Name any one product got from rabbits.

_____

33. How are gills useful to a mushroom?

_____

34. Give one example of a physical change.

_____

35. Why is it advisable to cook from a raised place at home?

_____

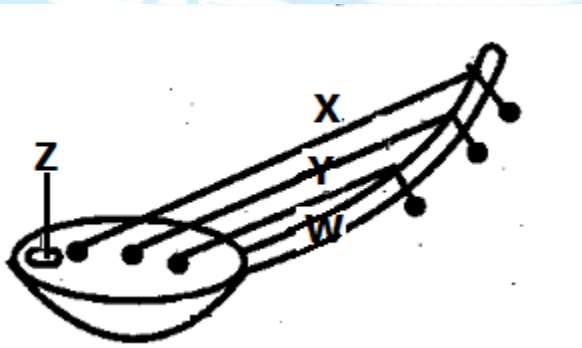

Below is a diagram of a bow harp. Use it to answer questions 36 and 37.

36. Which of the above string will produce low pitched sound?

_____

37. How is part marked **z** useful in the above instrument?

_____

38. Why is water regarded to be matter?

_____

39. State one way you can care for a sick person.

_____

40. In which part of the lung does gaseous exchange takes place?

_____

Section B (60 marks)

41(a) Name the component of air which takes the largest percentage of air.

_____

(b) State the property of air that enables a person to take a soda using a straw.

_____

(c) Give one way in which air can be dangerous to man.

_____

(d) Which component of air is produced during respiration?

_____

42.

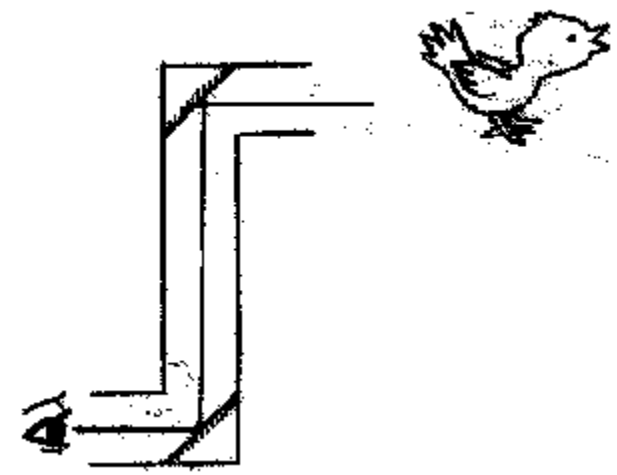

The diagram below shows an optical device. Use it to answer questions about it.

(a) Name the instrument shown above.

_____

(b) State the type of mirror used in the device.

_____

(c) Give one use of the device.

_____

(d) What principle does the device above use to operate.

_____

43(a) How is a latrine useful in a home?

_____

(b) Why should there be a hand washing facility near a latrine?

_____

(c) State the importance of a vent pipe on a VIP latrine.

_____

(d) What is the danger of pouring chemicals in a pit latrine?

_____

44(a) How does heat travel through a vacuum?

_____

(b) Give a reason why the handle of a frying pan is made of wood.

_____

(c) In which way is heat energy a danger to man?

_____

(d) State the importance of having a fire extinguisher in a school.

_____

45(a) Name the type of weather that make school children discover the use of a school sweater.

_____

(b) What role does the sweater play during that weather?

_____

(c) How is the sun useful in rain formation?

_____

(d) Name the weather instrument used to measure the amount of rainfall received in an area.

_____

46.

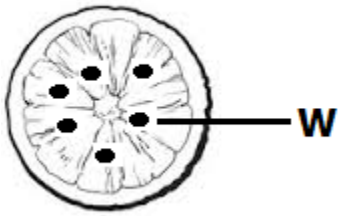

The diagram below is of a fruit. Use it to answer questions about it.

(a) Name layer marked W.

_____

(b) Under what group of succulent fruits does the fruit above below?

_____

(c) Give a reason to support your answer in (b).

_____

(d) How is the fruit likely to be dispersed?

_____

47. **The table below shows a food chain. Use it to answer questions about it.**

beans → hen → snake → kite → X

(a) Name the produces.

_____

(b) Why is a snake called a secondary consumer?

_____

(c) Name one group of organisms represented by **x**.

_____

(d) How are such organisms important in the food chain?

_____

48(a) Name two types of poultry kept in Uganda.

(i) _____

(ii) _____

(b) Give one purpose for keeping one of the types of poultry mentioned in (a) above.

_____

(c) State one disease caused by protozoa in poultry.

_____

49.

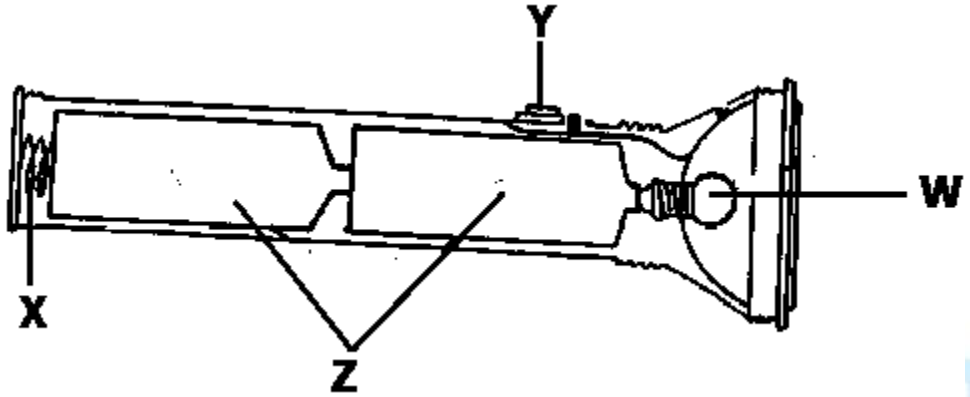

Below is an electric torch. Use it to answer questions about it.

(a) Name part labeled **X**.

_____

(b) State the function of part marked **Y**.

_____

(c) State one energy change at part **W** when the switch is closed.

_____

(d) Calculate the voltage in the torch.

_____

50(a) Under what group of invertebrate is a snail?

_____

(b) How does a snail protect itself?

_____

(c) Give one danger of snail to man.

_____

(d) Why does a snail produce slime as it moves?

_____

51. **Match the items in list A to that in list B.**

A	**B**
liver	uric acid
lungs	lactic acid

kidney bile juice

skin carbon dioxide

(a) liver _____

(b) lungs _____

(c) kidney _____

(d) skin _____

52. Juma was running a ten thousand metre race around the field, he suddenly collapsed.

(a) What accident did Juma sustain that caused the collapsing?

_____

(b) What factor caused the accident mentioned in (a) above?

_____

(c) Imagine you are a first aider. What first aid would you give to Juma?

_____

(d) State one quality of a good first aider.

_____

53(a) What happens to the food in the ileum?

_____

(b) How is the ileum adapted to its function?

_____

(c) Why is there no digestion in the colon?

_____

(d) Give one disorder of the digestive system.

_____

54(a) State the element of PHC that checks on the population of a country.

_____

(b) Give the importance of water and sanitation as an element of Primary Health Care.

_____

(c) How can a family get involved in PHC?

_____

(d) Mention one principle of PHC.

_____

55.

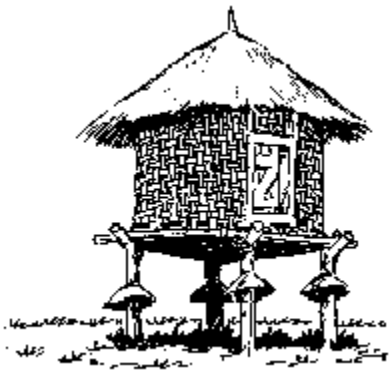

The diagram below shows a storage facility. Use it to answer questions about it.

(a) Name the facility.

_____

(b) How is the facility useful to farmers?

_____

(c) How is the structure adapted to controlling animal pests?

_____

(d) Why isn't it necessary for a tomato grower to have such a structure?

_____

"The fear of the Lord is the beginning of wisdom". **Proverbs 1:7**

Good luck and God bless you.